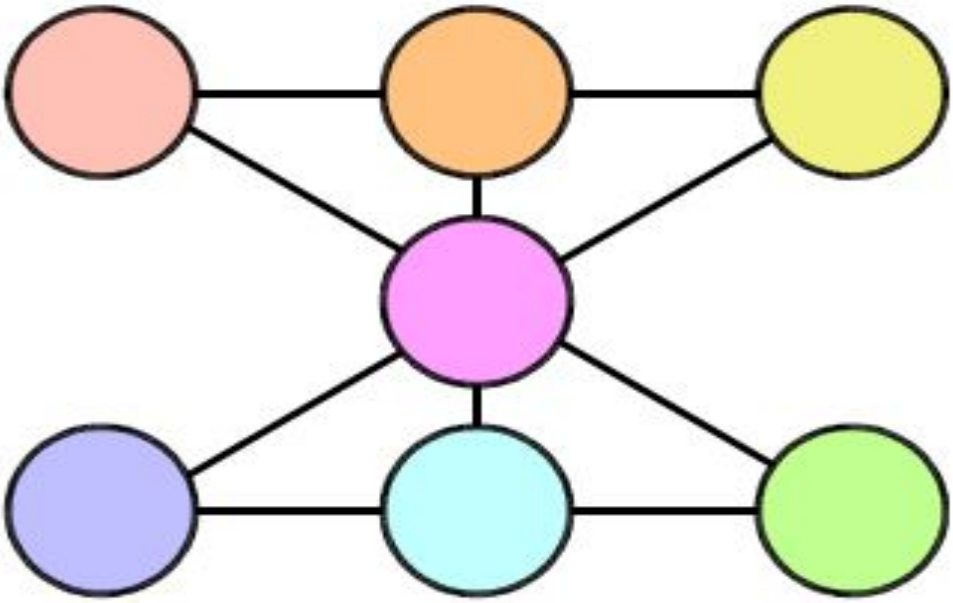

Can you put the numbers 1 to 7 in each circle so that the total of every line is 12?

Bee & Ant Puzzle

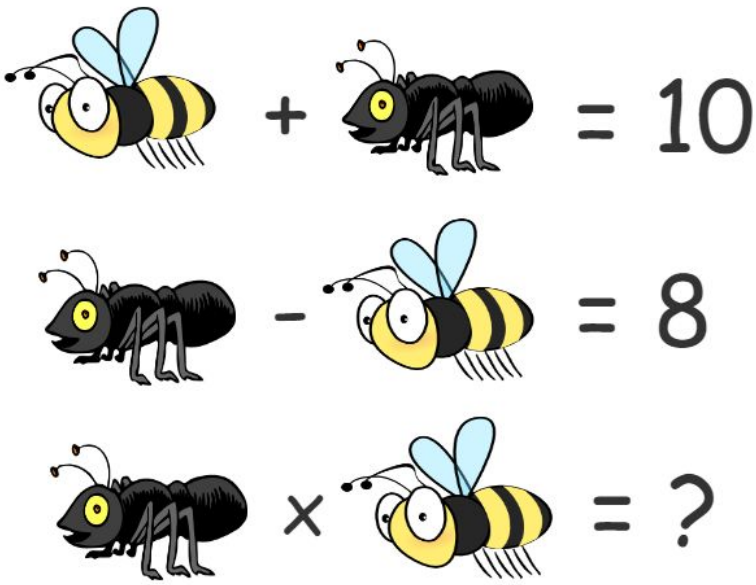

BrainFans.com

Can you fill in the missing numbers?

6	+		=	14
+		+		+
	+	9	=	16
=		=		=
13	+		=	

20	-	12	=	
+		+		+
25	-		=	13
=		=		=
	-		=	

Can you fill every row and column with the numbers 1-4?

3			2
	4	1	
	3	2	
4			1

2	3	4	1
3	4	1	2